# Rozwiąż zadanie

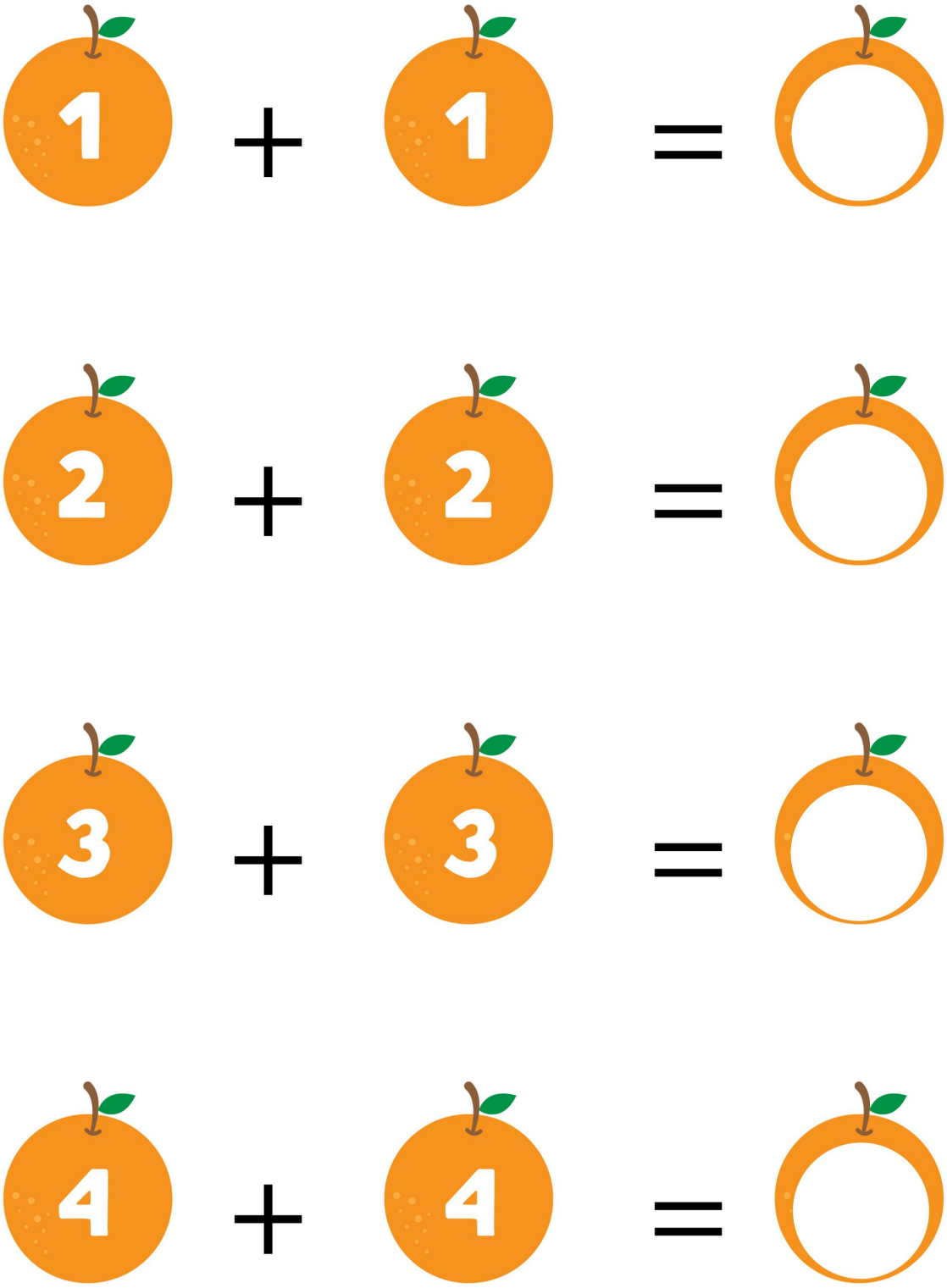


Owca Balbinka

# Zaznacz prawidłową cyfrę

| | |
|---|---|
| 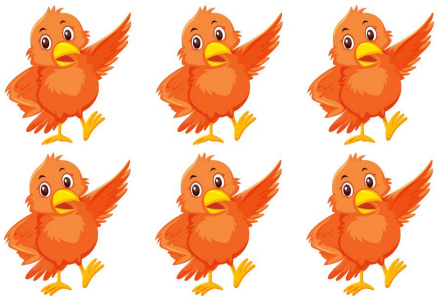 | 4 5 6 7 |
| 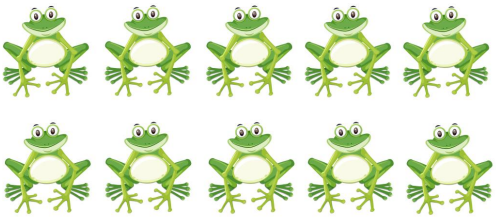 | 7 8 9 10 |
| 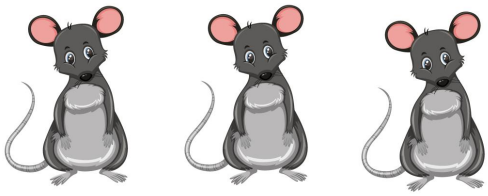 | 2 3 4 5 |
| 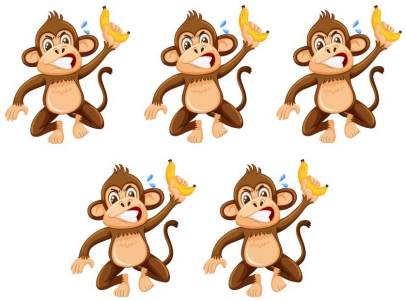 | 3 4 5 6 |

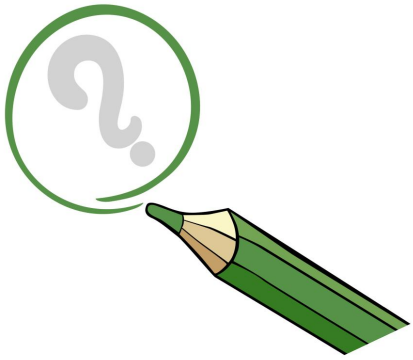

Owca Balbinka

# Wpisz prawidłową ilość owoców

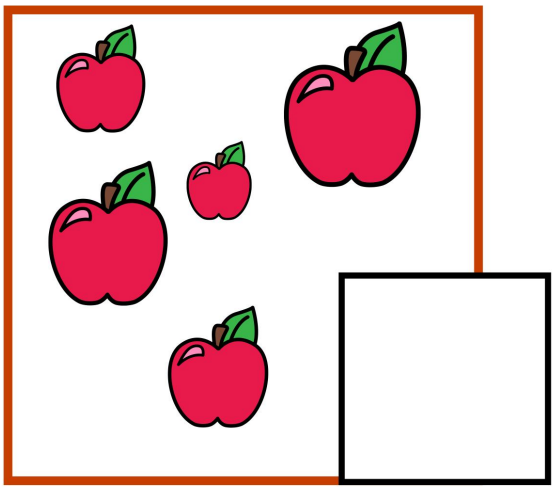

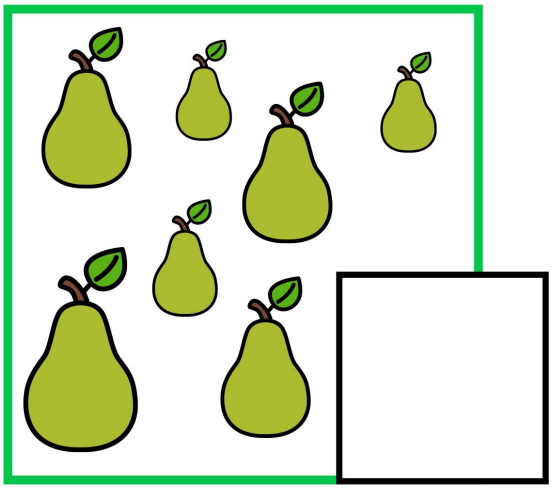

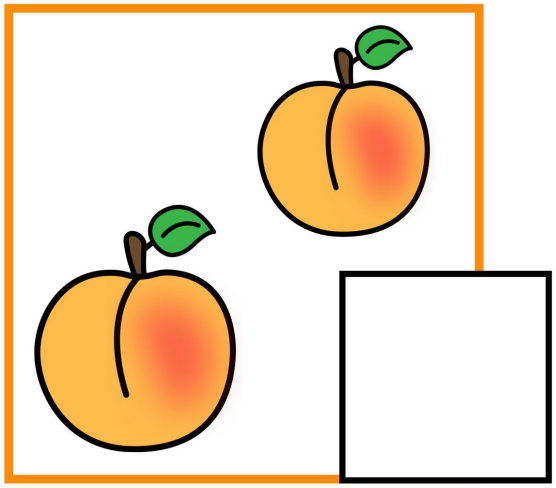

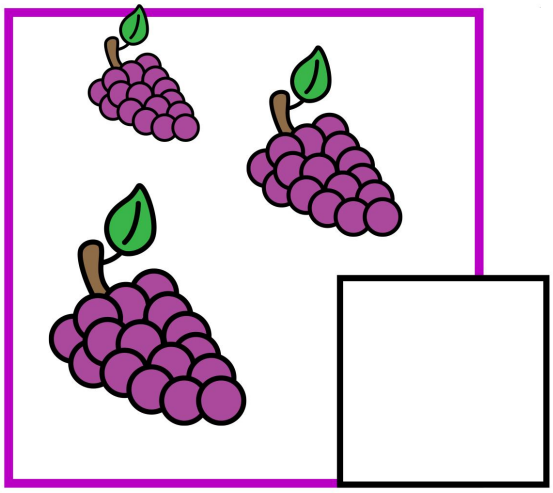

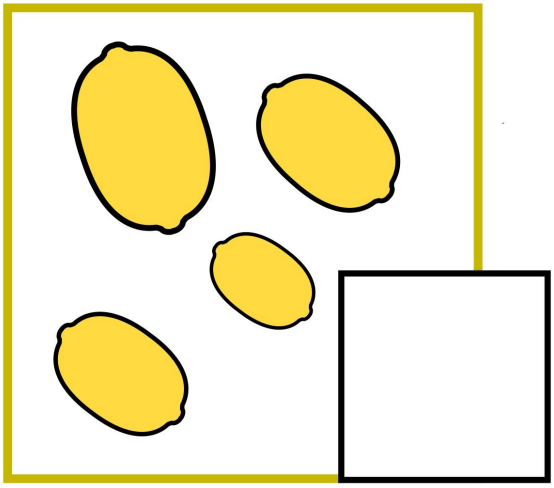

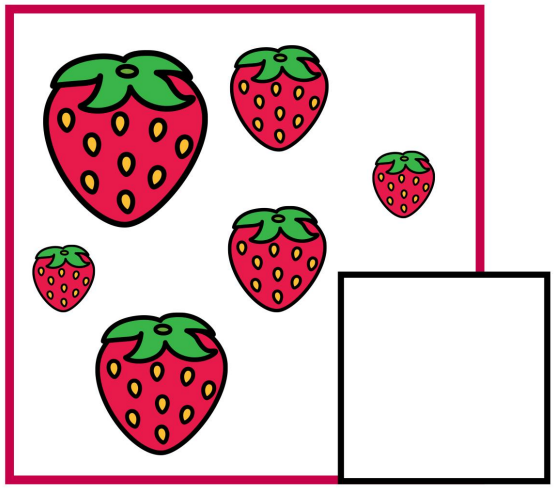

Owca Balbinka

# Wpisz odpowiednią ilość owadów

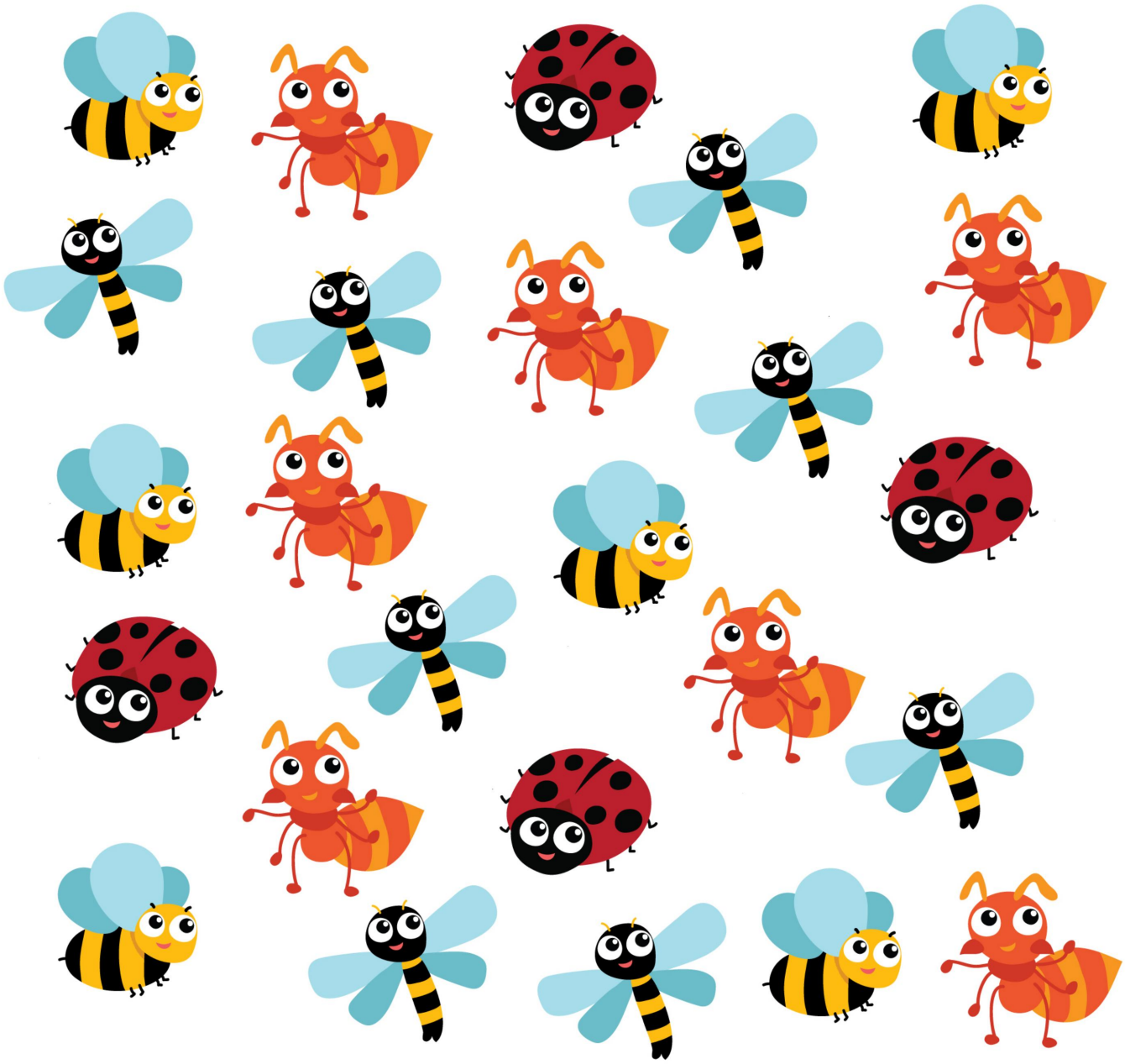

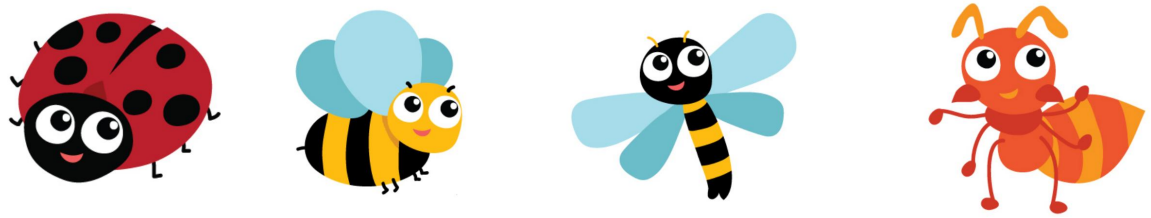

..... ..... ..... .....

Owca Balbinka

# Wpisz odpowiednią ilość figur

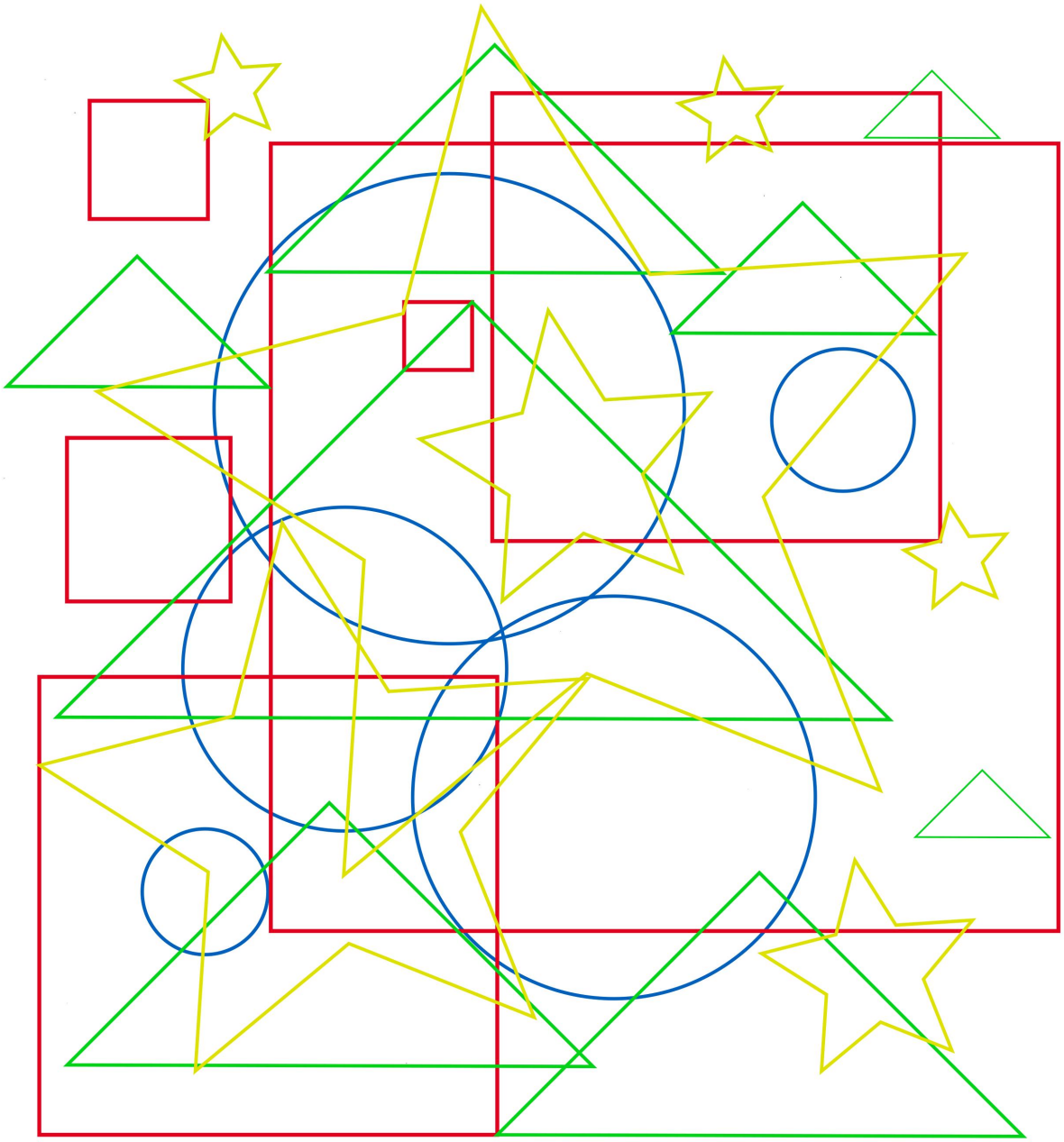

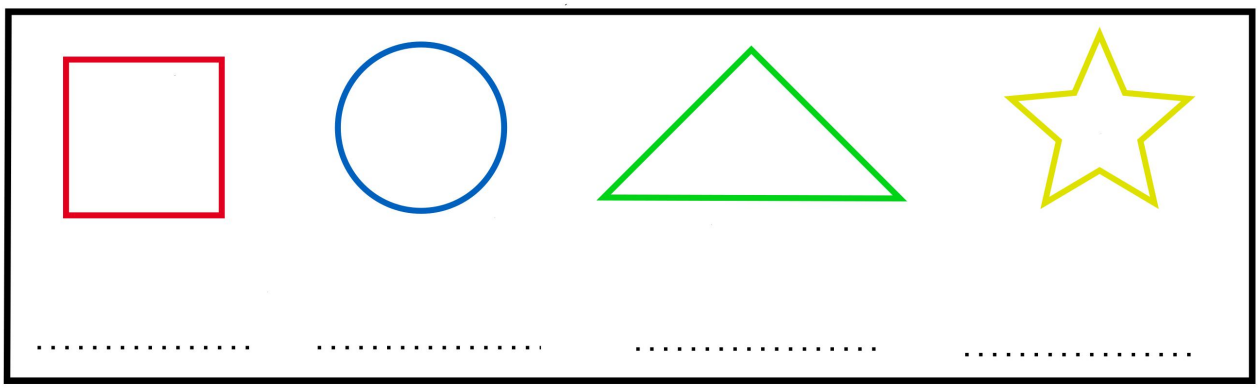


Owca Balbinka

# Rozwiąż zadanie

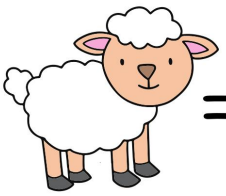 =1 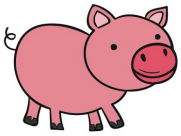 =2 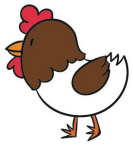 =3 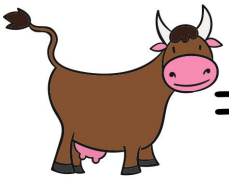 = 4

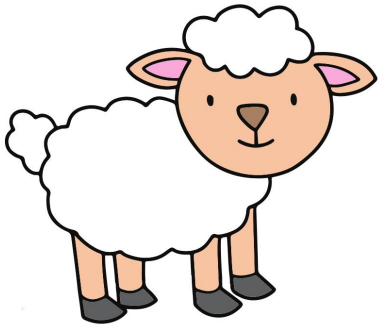 + 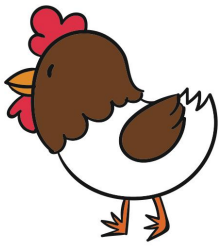 =

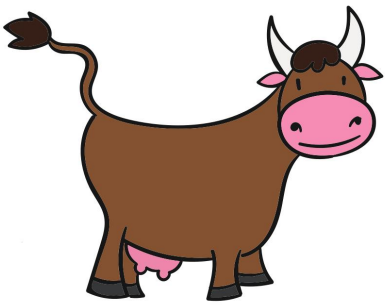 + 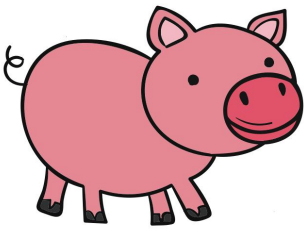 =

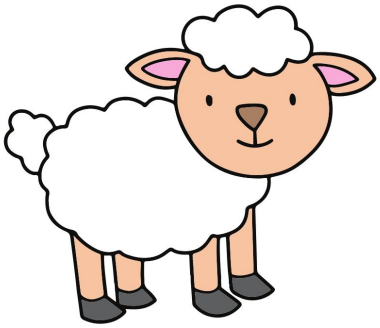 + 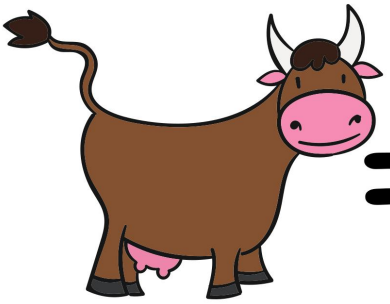 =

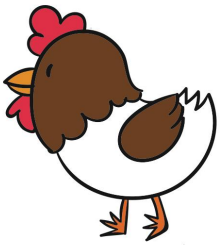 + 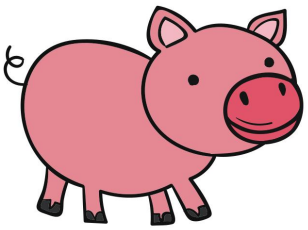 =

Owca Balbinka